Please write clearly in block capitals.

Centre number | | | | | | Candidate number | | | | |

Surname _____

Forename(s) _____

Candidate signature _____

GCSE MATHEMATICS

H

Higher Tier Paper 1 Non-Calculator

Thursday 25 May 2017 Morning Time allowed: 1 hour 30 minutes

Materials

For this paper you must have:
- mathematical instruments.

You must **not** use a calculator.

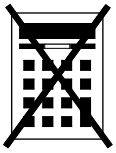

Instructions
- Use black ink or black ball-point pen. Draw diagrams in pencil.
- Answer **all** questions.
- You must answer the questions in the spaces provided. Do not write outside the box around each page or on blank pages.
- Do all rough work in this book. Cross through any work you do not want to be marked.

Information
- The marks for questions are shown in brackets.
- The maximum mark for this paper is 80.
- You may ask for more answer paper, graph paper and tracing paper. These must be tagged securely to this answer book.

Advice
- In all calculations, show clearly how you work out your answer.

For Examiner's Use	
Pages	Mark
2–3	
4–5	
6–7	
8–9	
10–11	
12–13	
14–15	
16–17	
18–19	
20–21	
22–23	
24–25	
TOTAL	

Do not write outside the box

Answer **all** questions in the spaces provided

1 Simplify $2^5 \times 2^3$

Circle your answer.

[1 mark]

4^8 2^8 2^{15} 4^{15}

2

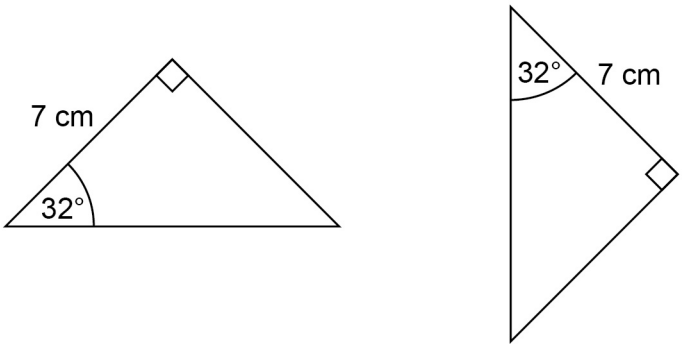

Not drawn accurately

Circle the reason why these triangles are congruent.

[1 mark]

SSS SAS ASA RHS

3 Which of these is a geometric progression?

Circle your answer.

[1 mark]

2, 4, 6, 8, 10 2, 3, 5, 8, 12

2, 6, 18, 54, 162 2, 6, 10, 14, 18

Do not write outside the box

4 $a : b = 4 : 3$

Circle the correct statement.

[1 mark]

b is $\frac{4}{7}$ of a $\quad$ b is $\frac{3}{7}$ of a $\quad$ b is $\frac{4}{3}$ of a $\quad$ b is $\frac{3}{4}$ of a

5 Write 36 as a product of prime factors.

Give your answer in index form.

[3 marks]

Answer _____

Turn over for the next question

7

Do not write outside the box

6 The table shows information about the times for 10 people to complete a task.

Time, t (minutes)	**Frequency**
$0 < t \leqslant 20$	1
$20 < t \leqslant 40$	6
$40 < t \leqslant 60$	3

These statements are about the mean and range of the actual times.

Tick the correct box for each statement.

[4 marks]

	True	**False**
The mean could be less than 20 minutes	☐	☐
The mean could be more than 40 minutes	☐	☐
The mean could be less than 40 minutes	☐	☐
The range could be more than 40 minutes	☐	☐
The range could be less than 40 minutes	☐	☐
The range could be more than 60 minutes	☐	☐

Do not write outside the box

7 $\frac{3}{5}$ of a number is 162

Work out the number.

[2 marks]

Answer _____

8 x km/h = y mph

Use 8 km/h = 5 mph to write a formula for y in terms of x.

[2 marks]

Answer _____

Turn over for the next question

8

Do not write outside the box

9 (a) Density = $\frac{\text{mass}}{\text{volume}}$

The mass of solid A is 6 times the mass of solid B.
The volume of solid A is 3 times the volume of solid B.

Complete the sentence.

[1 mark]

The density of solid A is _____ times the density of solid B.

9 (b) Average speed = $\frac{\text{distance}}{\text{time}}$

If the distance is halved and the time is doubled, what happens to the average speed?
Circle your answer.

[1 mark]

$\times 2$ $\times 4$ no change $\div 2$ $\div 4$

Do not write outside the box

10 Solve the simultaneous equations.

$$2x + y = 18$$
$$x - y = 6$$

[3 marks]

Answer _____

Turn over for the next question

5

Do not write outside the box

11 Billy wants to buy these tickets for a show.

4 adult tickets at £15 each

2 child tickets at £10 each

A 10% booking fee is added to the ticket price.

3% is then added for paying by credit card.

Work out the **total** charge for these tickets when paying by credit card.

[5 marks]

Answer £ _____

Do not write outside the box

12

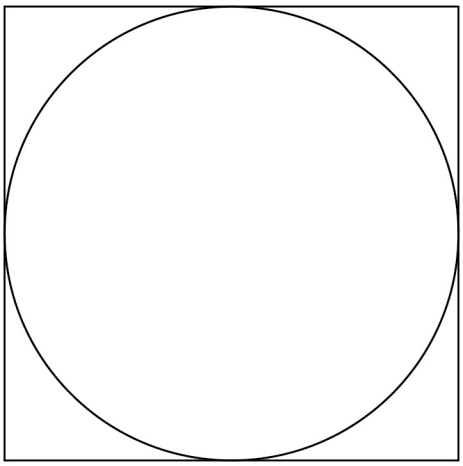

Here is a circle touching a square.

Not drawn accurately

The area of the square is 64 cm^2

Work out the area of the circle.

Give your answer in terms of π.

[3 marks]

Answer _____ cm^2

Turn over for the next question

8

Do not write outside the box

13 Write the number six million five thousand two hundred in standard form.

[2 marks]

Answer _____

14 Solve $-3x > 6$

[1 mark]

Answer _____

15 $\frac{1}{6}$, $\frac{1}{7}$, $\frac{1}{8}$ and $\frac{1}{9}$ are four fractions.

How many of these fractions convert to a recurring decimal?

Circle your answer.

[1 mark]

0 1 2 3 4

Do not write outside the box

16 A fair spinner has five equal sections numbered 1, 2, 3, 4 and 5

A fair six-sided dice has five red faces and one green face.

The spinner is spun.

If the spinner shows an even number, the dice is thrown.

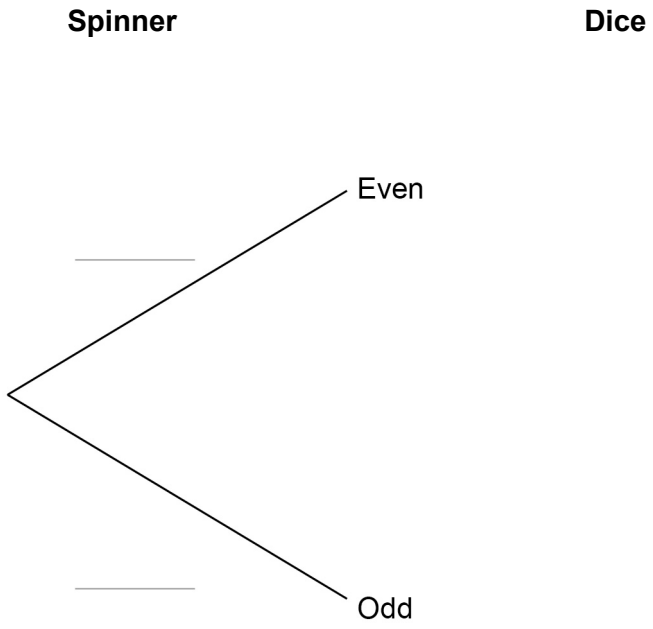

16 (a) Complete the tree diagram for the spinner and the dice.

[2 marks]

16 (b) Work out the probability of getting an even number and the colour green.

[2 marks]

Answer _____

8

Turn over ►

Do not write outside the box

17 *A* is the point (2, –5)

B is the point (4, –9)

17 (a) Show that the gradient of the straight line passing through *A* and *B* is –2

[2 marks]

17 (b) *C* is the point (–301, 601)

Does *C* lie on the straight line passing through *A* and *B*?

You **must** show your working.

[2 marks]

Answer _____

Do not write outside the box

18 Bottles of drink are for sale at three shops.

The normal price of a bottle is the same at each shop.

Shop A	**Shop B**
Buy 1 bottle	Buy 2 bottles
Get 2 more bottles at half price	Get 3 more bottles at half price

Shop C

30% off a bottle

What is the cheapest way to buy **exactly** 8 bottles?

You can buy from more than one shop.

You **must** show your working.

[3 marks]

Answer _____

7

Turn over ►

Do not write outside the box

19 Here is some information about the marks of 60 students in a test.

Mark, m	Frequency
$40 < m \leqslant 50$	9
$50 < m \leqslant 60$	16
$60 < m \leqslant 70$	20
$70 < m \leqslant 80$	8
$80 < m \leqslant 90$	7

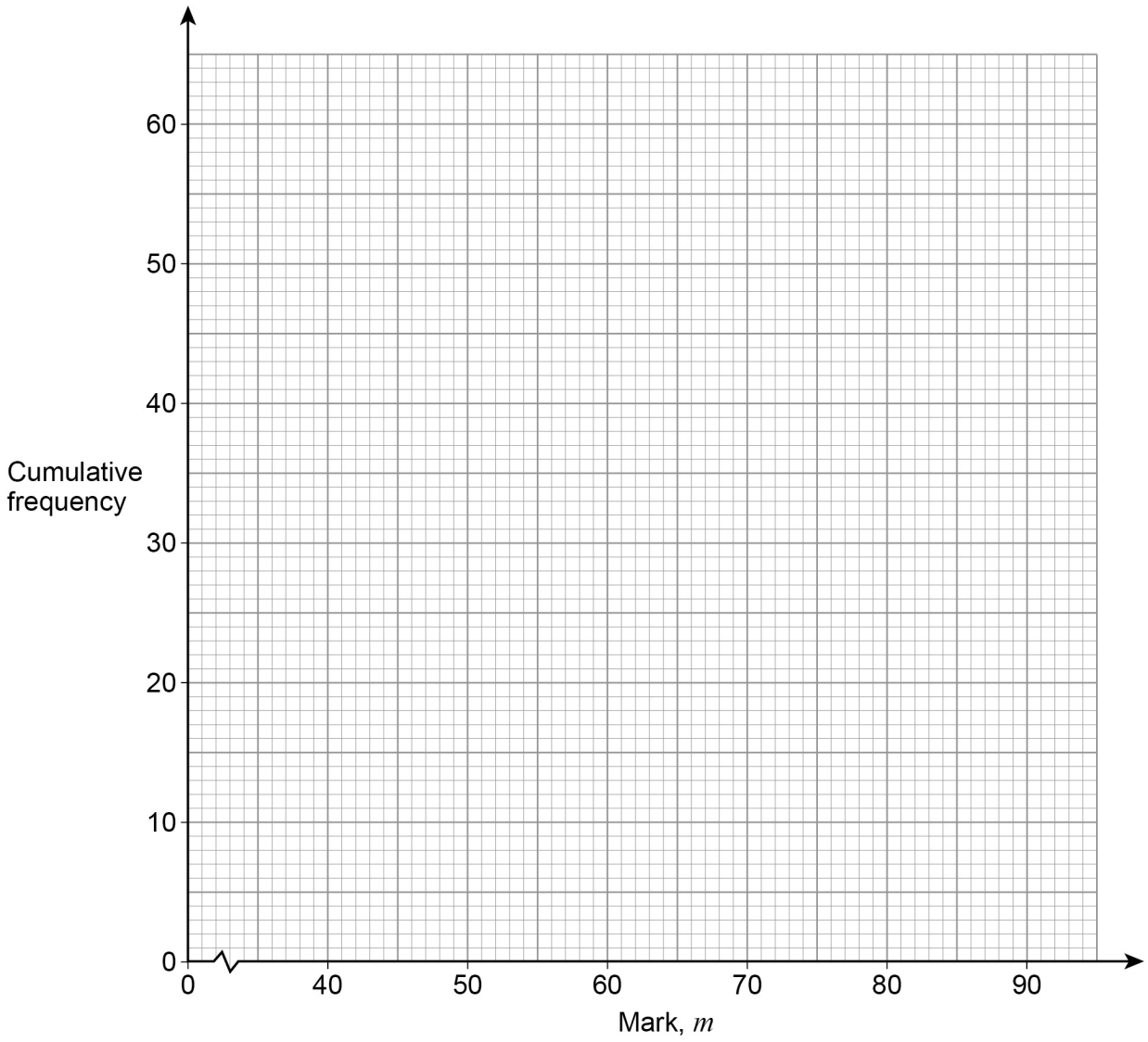

19 (a) On the grid, draw a cumulative frequency graph.

[3 marks]

Do not write outside the box

19 (b) Use your graph to estimate the lowest mark of the top 20% of students.

[2 marks]

Answer _____

20 Work out the diameter of the circle $x^2 + y^2 = 64$

Circle your answer.

[1 mark]

8 16 32 128

Turn over for the next question

6

Do not write outside the box

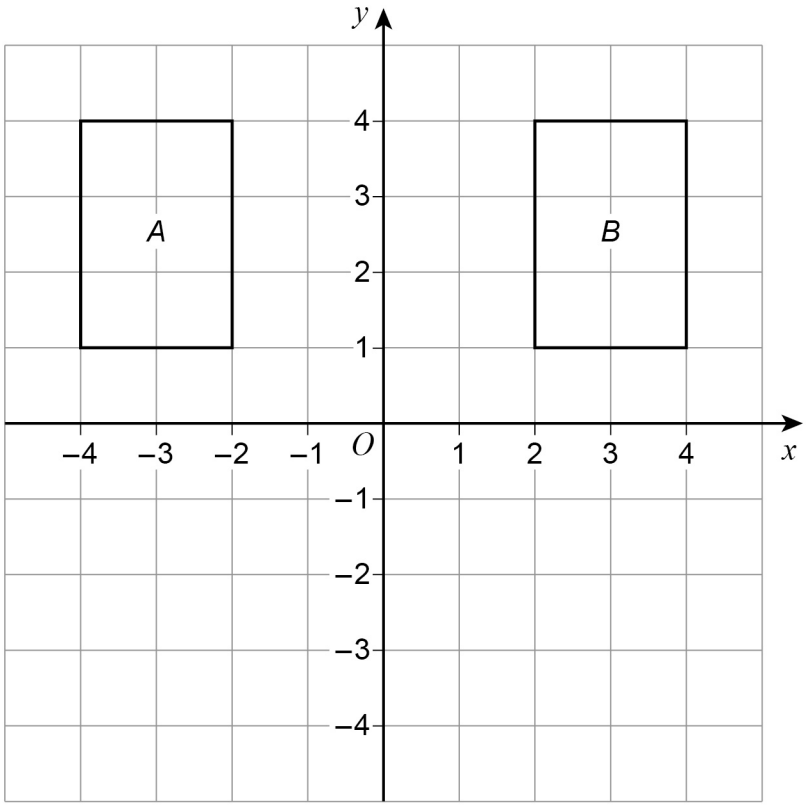

21 (a) The diagram shows rectangles A and B.

Rectangle A can be mapped to rectangle B by a **single** transformation.

Javed says,

"The **only** single transformation is a reflection in the y-axis because the rectangles are on opposite sides of the y-axis."

Is he correct?

Tick a box.

Yes ☐ No ☐

Give a reason for your answer.

[1 mark]

Do not write outside the box

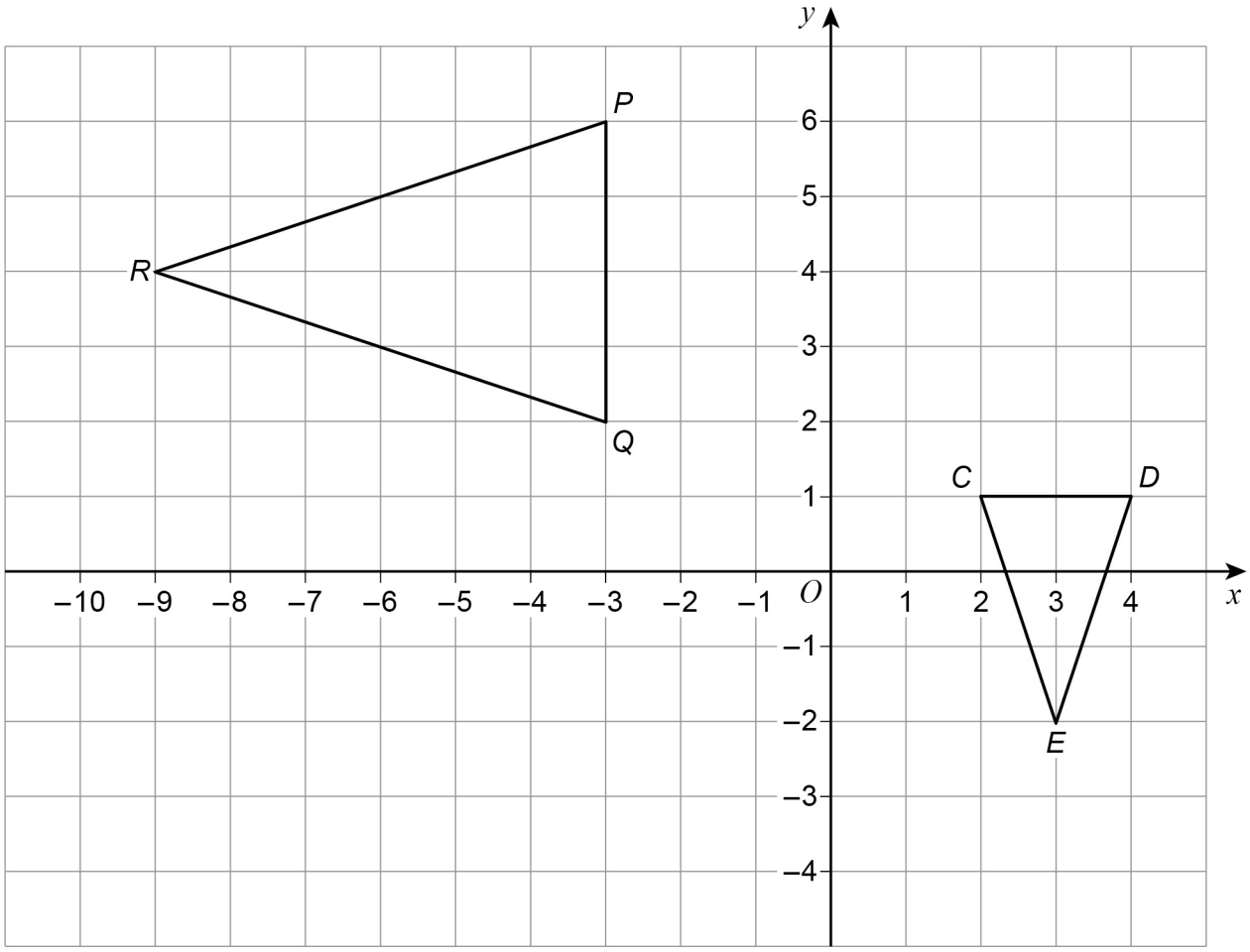

21 (b) This diagram shows triangles *CDE* and *PQR*.

CDE is mapped to *PQR* by combining two single transformations.
The first is a rotation of 90º anticlockwise about *E*.

Describe fully the second transformation.

[3 marks]

Turn over for the next question

4

Do not write outside the box

22

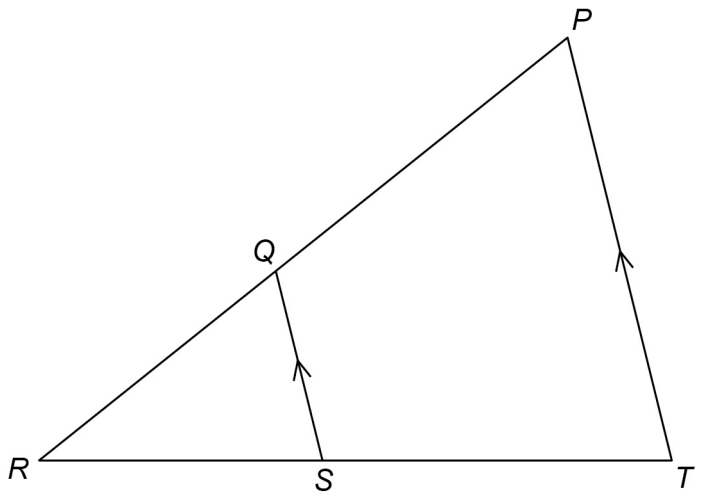

PRT and *QRS* are similar triangles.

Not drawn accurately

Which of these is equivalent to $\frac{QR}{PR}$?

Circle your answer.

[1 mark]

$\frac{RS}{ST}$ $\frac{QS}{PT}$

$\frac{PT}{QS}$ $\frac{RT}{RS}$

Do not write outside the box

23

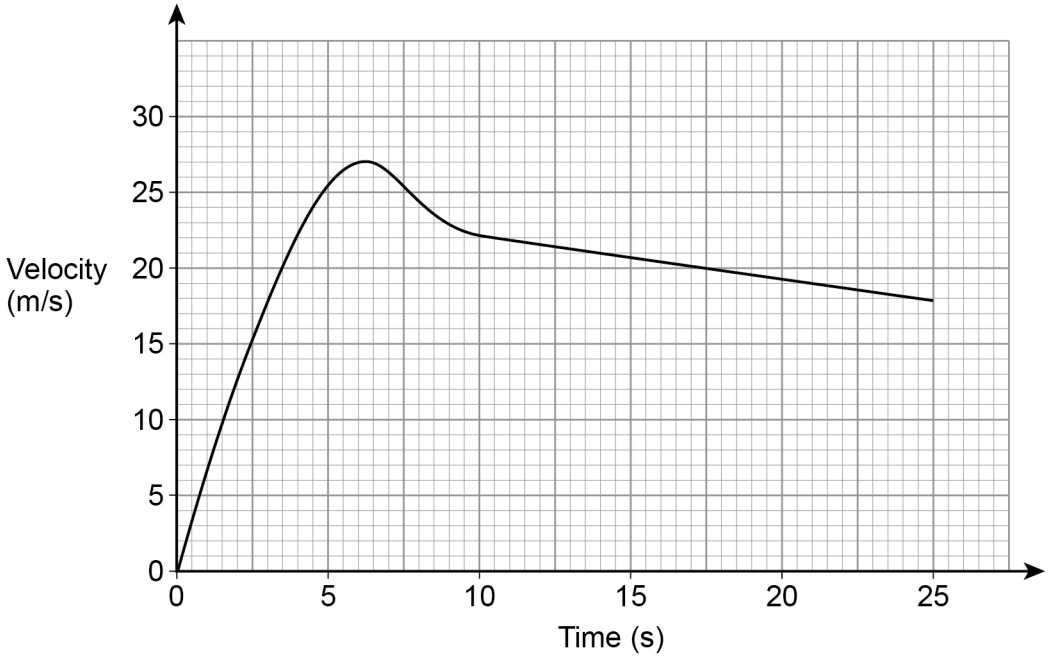

Here is a velocity-time graph of a motorbike for 25 seconds.

23 (a) After how many seconds was the acceleration zero?

[1 mark]

Answer _____ seconds

23 (b) Work out the distance travelled in the last 15 seconds.

[2 marks]

_____

_____

_____

_____

Answer _____ metres

4

Turn over ►

Do not write outside the box

24 (a) Work out $\sqrt{12\frac{1}{4}}$ as an improper fraction.

[1 mark]

Answer _____

24 (b) Work out $\sqrt[3]{16}$ as a power of 2

[2 marks]

Answer _____

Do not write outside the box

25 In an office there are twice as many females as males.

$\frac{1}{4}$ of the females wear glasses.

$\frac{3}{8}$ of the males wear glasses.

84 people in the office wear glasses.

Work out the number of people in the office.

[4 marks]

Answer _____

Turn over for the next question

7

Do not write outside the box

26 Expand and simplify $(x - 4)(2x + 3y)^2$

[4 marks]

Answer _____

Do not write outside the box

27

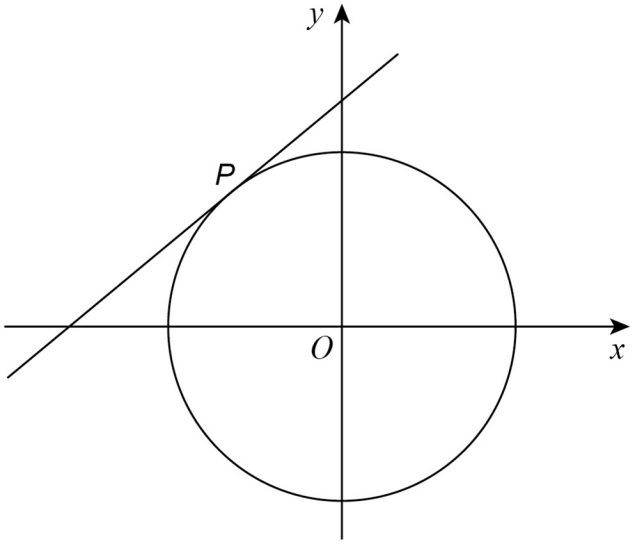

P (–1, 4) is a point on a circle, centre O

Not drawn accurately

Work out the equation of the tangent to the circle at P.

Give your answer in the form $y = mx + c$

[4 marks]

Answer _____

8

Turn over ►

Do not write outside the box

28

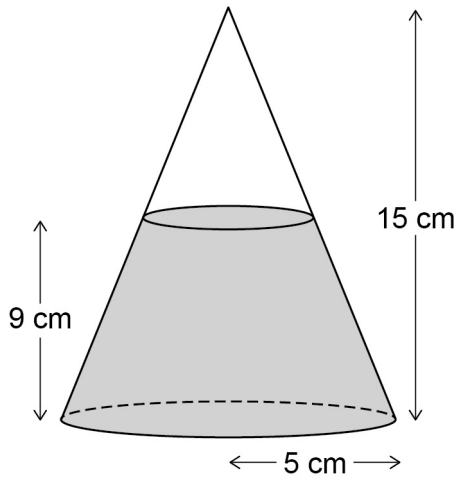

Volume of cone = $\frac{1}{3}\pi r^2 h$ where r is the radius and h is the perpendicular height.

A cone has a

horizontal base of radius 5 cm

height of 15 cm

The cone contains water to a depth of 9 cm

Work out the volume of the water, in cm^3

Give your answer in terms of π.

[4 marks]

Answer _____ cm^3

Do not write outside the box

29 Simplify $\dfrac{2\sin 45^\circ - \tan 45^\circ}{4\tan 60^\circ}$

Give your answer in the form $\dfrac{\sqrt{a}-\sqrt{b}}{c}$ where a, b and c are integers.

[4 marks]

Answer _____

END OF QUESTIONS

8

Do not write outside the box

There are no questions printed on this page

DO NOT WRITE ON THIS PAGE
ANSWER IN THE SPACES PROVIDED

Do not write outside the box

There are no questions printed on this page

DO NOT WRITE ON THIS PAGE
ANSWER IN THE SPACES PROVIDED

Do not write outside the box

There are no questions printed on this page

DO NOT WRITE ON THIS PAGE
ANSWER IN THE SPACES PROVIDED

Copyright Information

For confidentiality purposes, from the November 2015 examination series, acknowledgements of third party copyright material will be published in a separate booklet rather than including them on the examination paper or support materials. This booklet is published after each examination series and is available for free download from www.aqa.org.uk after the live examination series.

Permission to reproduce all copyright material has been applied for. In some cases, efforts to contact copyright-holders may have been unsuccessful and AQA will be happy to rectify any omissions of acknowledgements. If you have any queries please contact the Copyright Team, AQA, Stag Hill House, Guildford, GU2 7XJ.

Copyright © 2017 AQA and its licensors. All rights reserved.